Year 4

Multiplication and Division A

Name _____

1

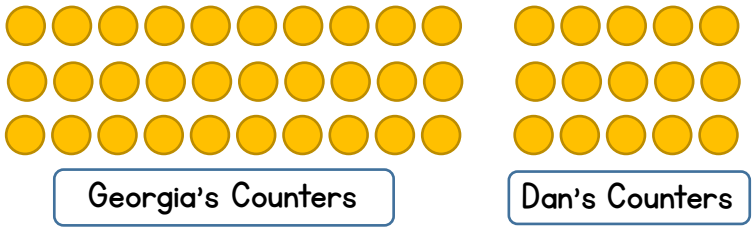

Georgia and Dan each have some counters.

Write down a multiplication to work out how many counters Georgia has.

☐ × ☐ = ☐

1 mark

Write down a multiplication to work out how many counters Dan has.

☐ × ☐ = ☐

1 mark

How many counters do they have altogether?

_____ counters

1 mark

2

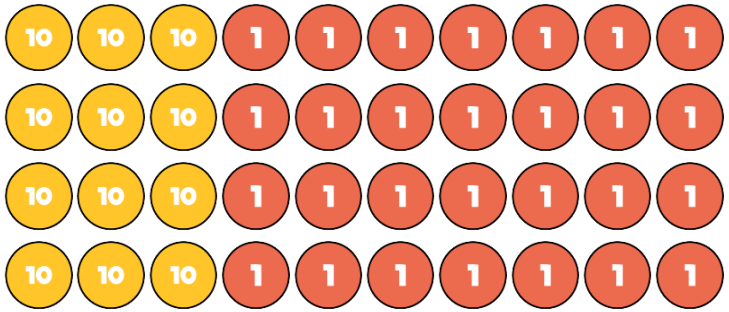

Amir is working out 37 × 4

He uses place value counters to help him.

Work out 37 × 4

Show all your working.

1 mark

3

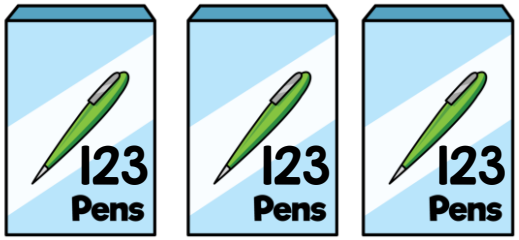

How many pens in total?

_____ pens

1 mark

4 Work out the following multiplications.

$36 \times 8 =$ _____

$215 \times 7 =$ _____

2 marks

5 Tina has £2,000
She buys 6 new paintings.
Each painting costs £259
How much money does she have left?

£ _____

2 marks

6 Work out $5 \times 797 \times 2 =$ _____

Show or explain your method.

2 marks

7 Complete the missing numbers.

	5	4	2
×			
			8

1

2 marks

8 A small bag of sweets contains 15 sweets.
A large bag of sweets contains 7 times as many as the small bag.
Max buys 8 bags of each.
How many sweets does he buy in total?

_____ sweets

2 marks

Circle how confident you feel with multiplication.

1	2	3	4	5
Not confident				Very confident