Ten in a Bed Number Bonds to 10

Can you write a number sentence about the teddy bears? How many are in the bed? How many have fallen out? How many are there altogether?

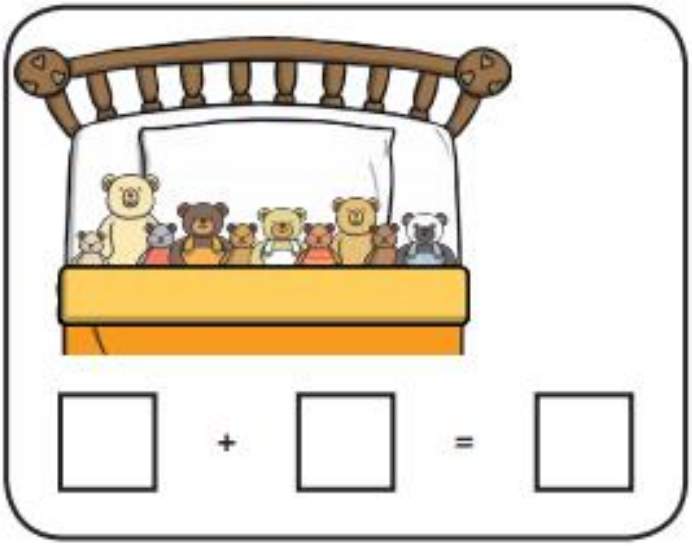

☐ + ☐ = ☐

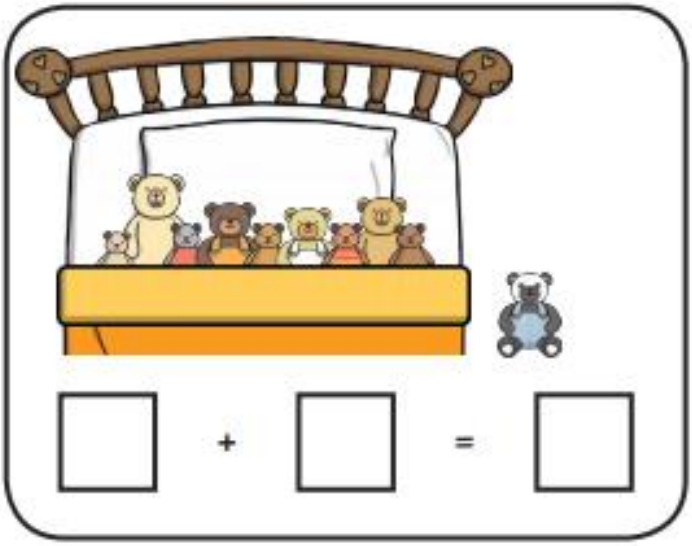

☐ + ☐ = ☐

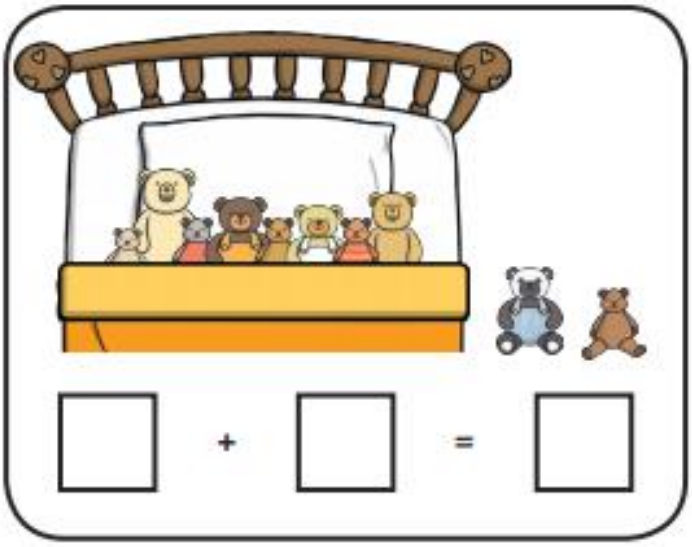

☐ + ☐ = ☐

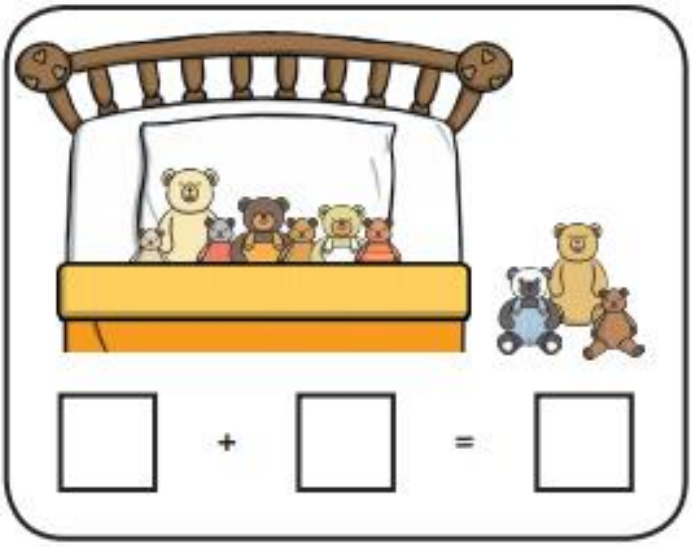

☐ + ☐ = ☐

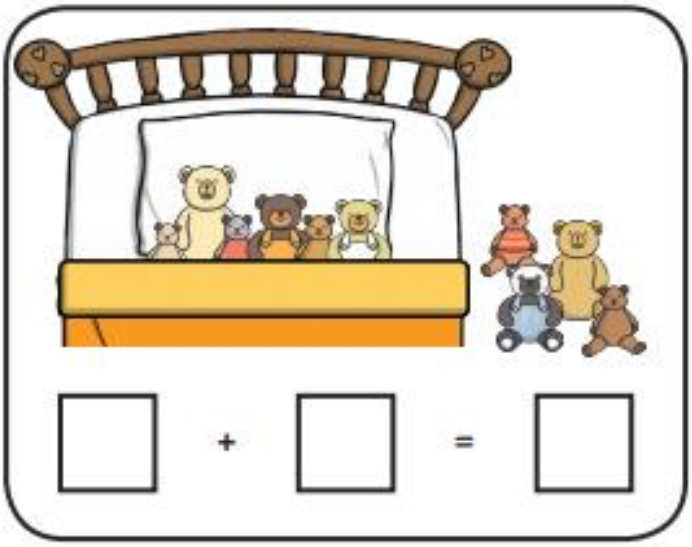

☐ + ☐ = ☐

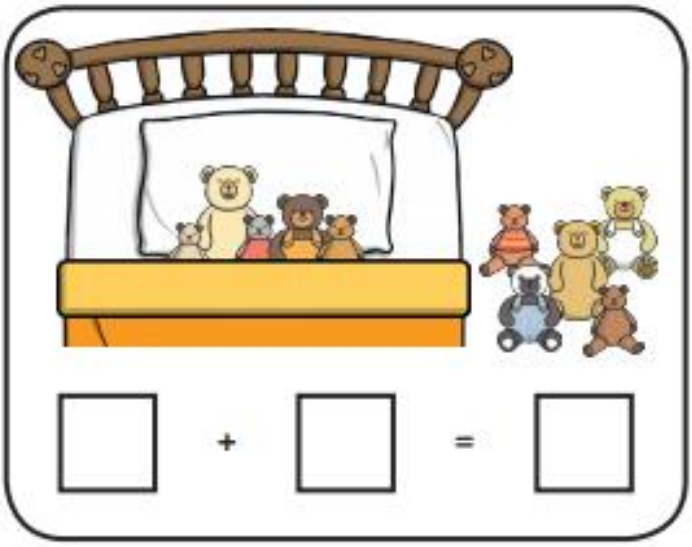

☐ + ☐ = ☐