Dinosaur Subtraction

Write the answers in the circles.

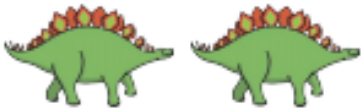 - 1 = ◯

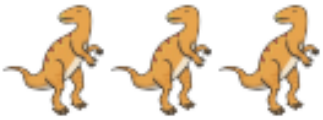 - 2 = ◯

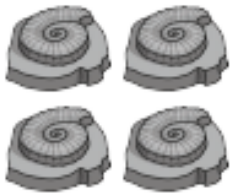 - 1 = ◯

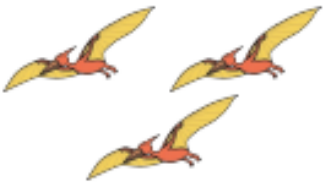 - 1 = ◯

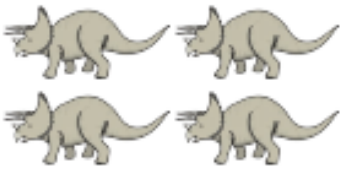 - 3 = ◯

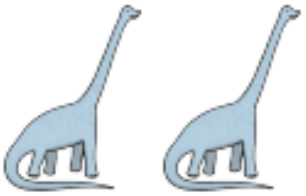 - 2 = ◯